Meine Bilder zur 4er-Reihe Name: _____

Pferd Pferde	1	2	3	4	5	6	7	8	9	10
Beine										

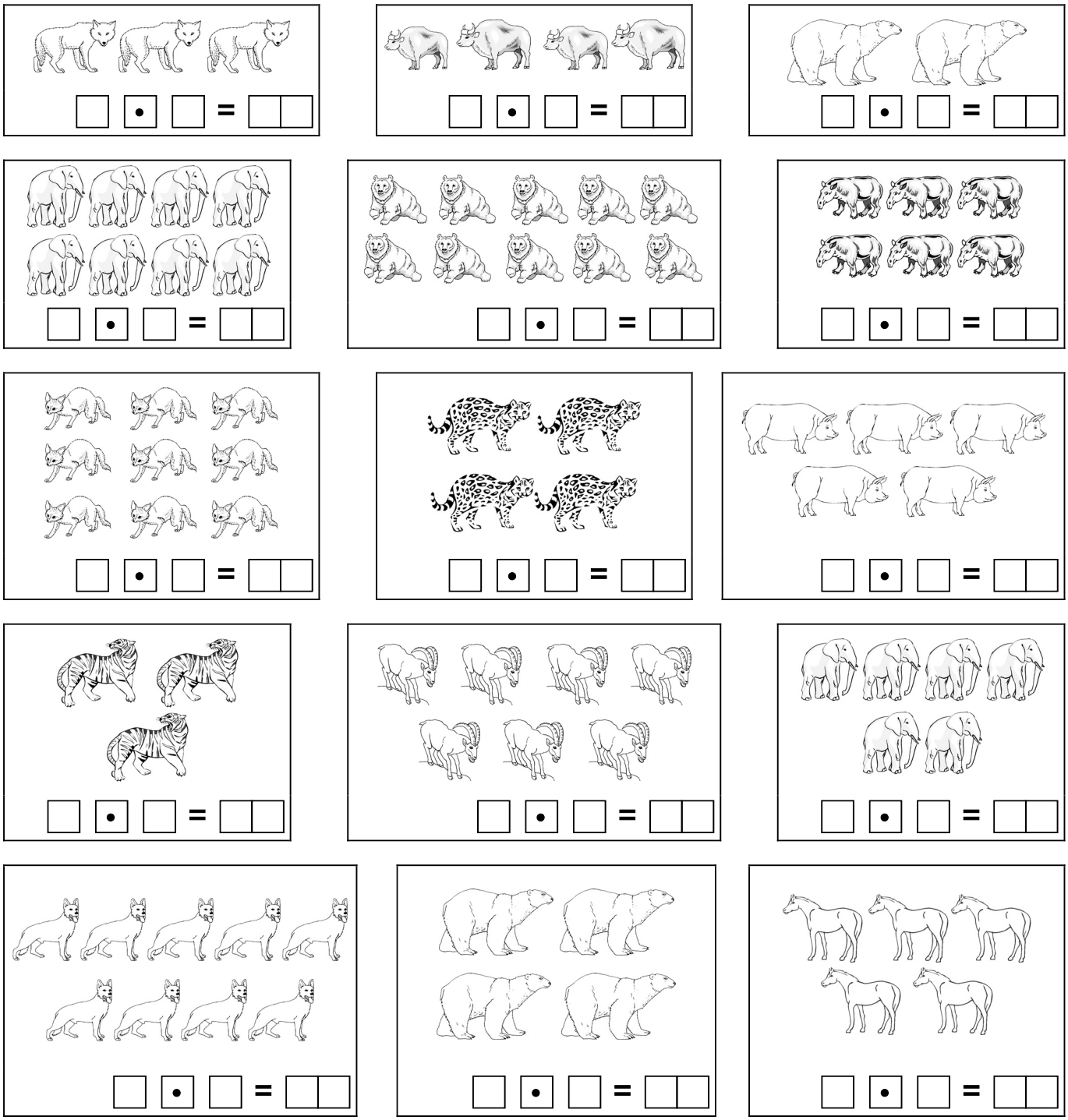

Wie viele Beine sind es? Schreibe die passenden Malaufgaben!

Copyright © 2008 Medienwerkstatt Mühlacker Verlagsgesellschaft mbH und deren Lizenzgeber. Alle Rechte vorbehalten.